Name: _____ Date: _____

PUZZLE TIME!

Directions: Find the value of each symbol in the multiplication table.

	2		
		15	18
4		20	
	12	30	36

Mashup Math LLC 2019 | All Rights Reserved | Visit www.mashupmath.com for More K-12 Math Activities!